Cambridge Assessment International Education

Cambridge International AS & A Level

GEOGRAPHY **9696/23**

Paper 2 Core Human Geography **May/June 2021**

INSERT **1 hour 30 minutes**

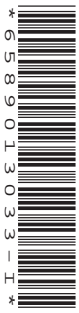

INFORMATION

- This insert contains all the resources referred to in the questions.
- You may annotate this insert and use the blank spaces for planning. **Do not write your answers** on the insert.

This document has **4** pages.

DC (MS/CT) 197593/1
© UCLES 2021

Table 1.1 for Question 1

Average age of mothers at birth of their first child and total fertility rate (TFR) for selected countries

country	average age of mother at birth of their first child	TFR
Greece	31.2	1.43
Singapore	30.5	0.83
Denmark	29.1	1.73
Australia	28.7	1.77
The Philippines	23.0	3.02
Egypt	22.7	3.47
Nigeria	20.3	5.07
Angola	19.4	6.16
Mali	18.8	6.01

© UCLES 2021

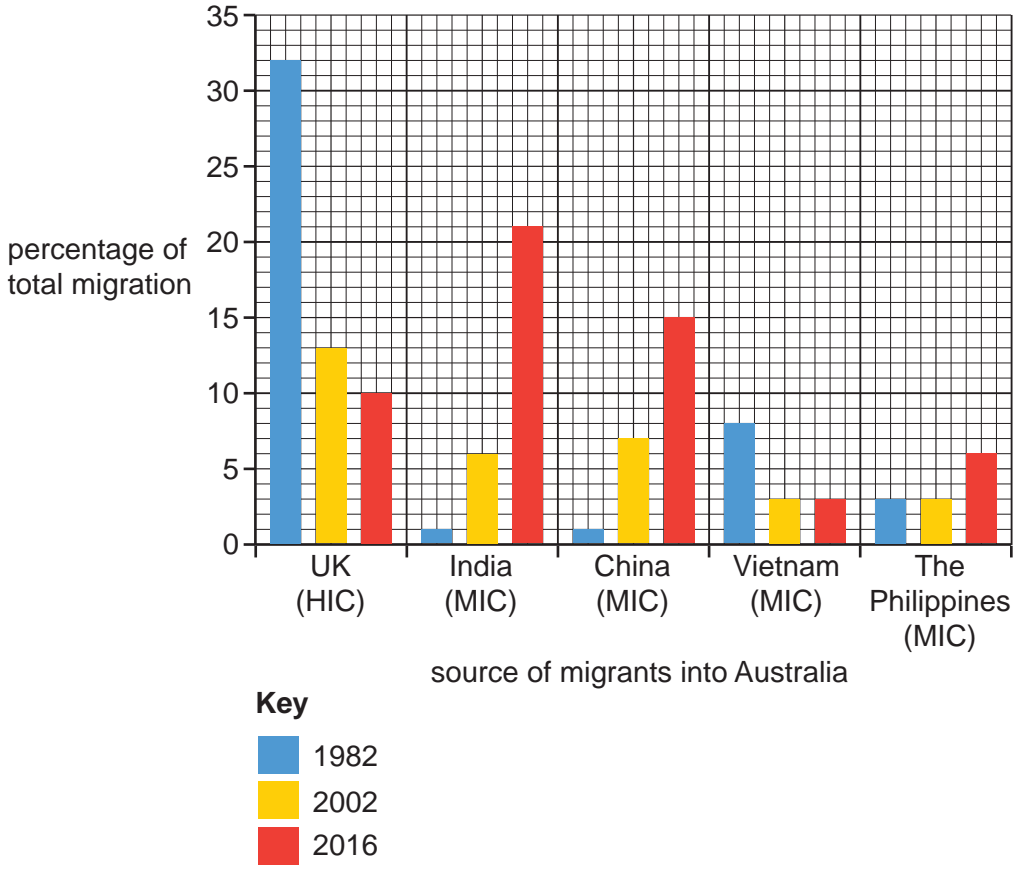

Fig. 2.1 for Question 2

Main sources of migrants into Australia, an HIC in Australasia, 1982, 2002 and 2016

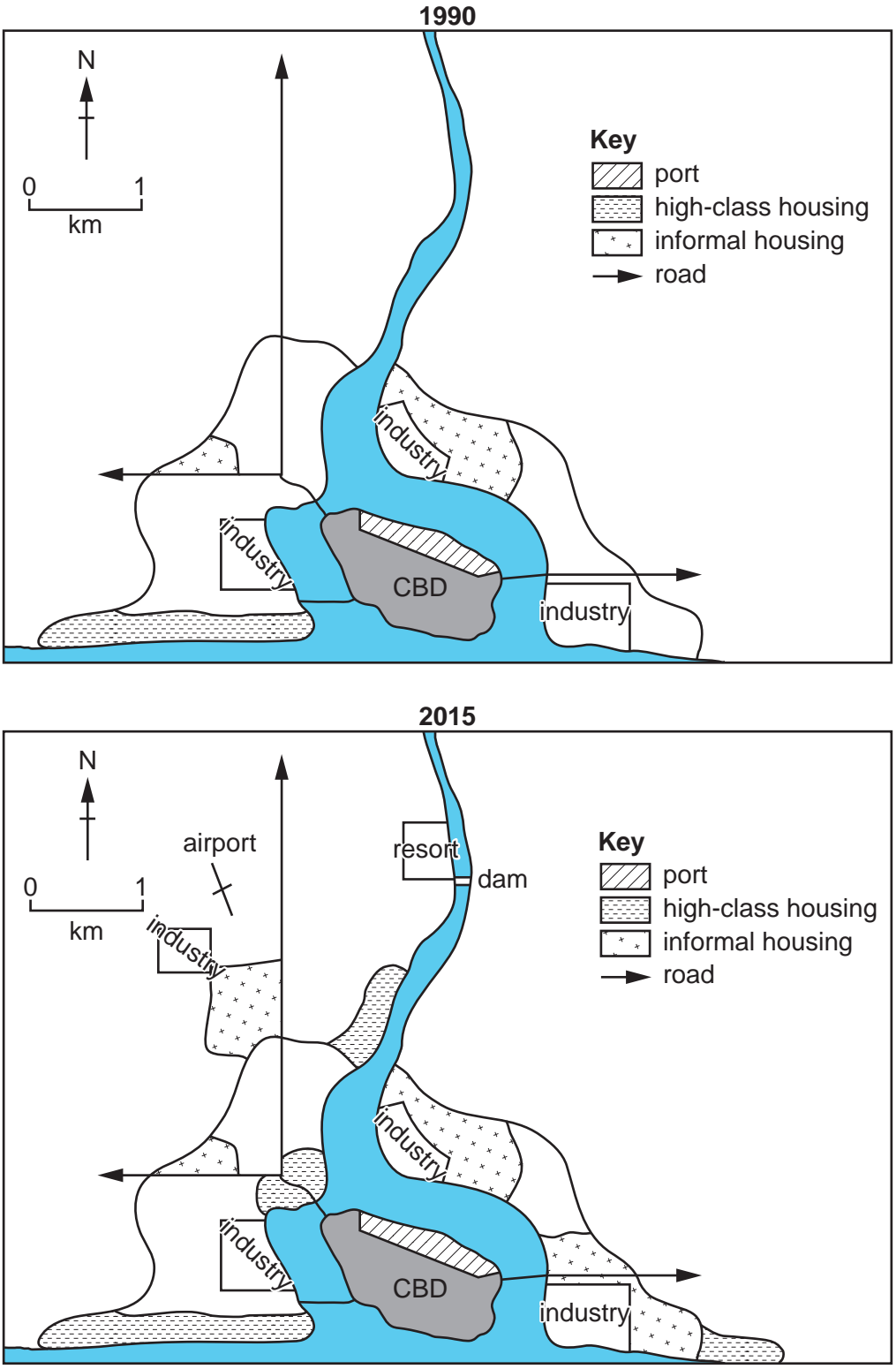

Fig. 3.1 for Question 3

Part of the same urban area of a city in an MIC, 1990 and 2015

Permission to reproduce items where third-party owned material protected by copyright is included has been sought and cleared where possible. Every reasonable effort has been made by the publisher (UCLES) to trace copyright holders, but if any items requiring clearance have unwittingly been included, the publisher will be pleased to make amends at the earliest possible opportunity.

To avoid the issue of disclosure of answer-related information to candidates, all copyright acknowledgements are reproduced online in the Cambridge Assessment International Education Copyright Acknowledgements Booklet. This is produced for each series of examinations and is freely available to download at www.cambridgeinternational.org after the live examination series.

Cambridge Assessment International Education is part of the Cambridge Assessment Group. Cambridge Assessment is the brand name of the University of Cambridge Local Examinations Syndicate (UCLES), which itself is a department of the University of Cambridge.

© UCLES 2021